CHEMISTRY 133
Additional Problem 1.2.6

1.2.6. Sketch waveforms or Fourier transforms of waveforms

a) assume infinite waveform

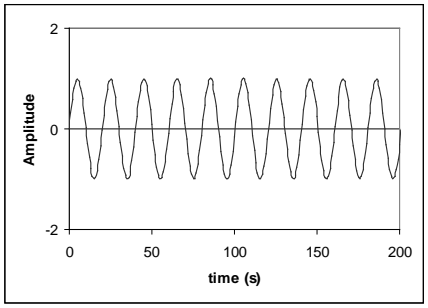

F.T. →

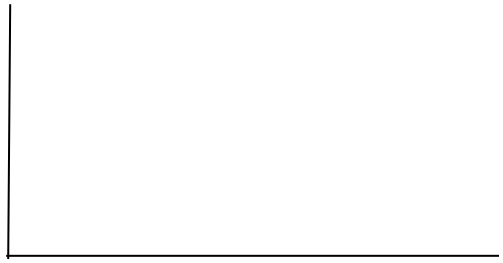

b)

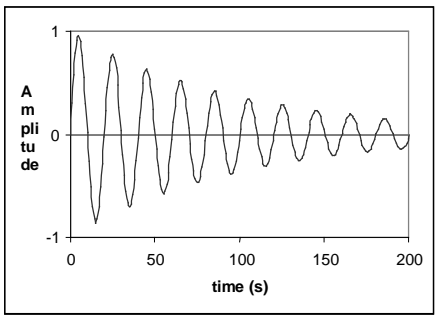

F.T. →

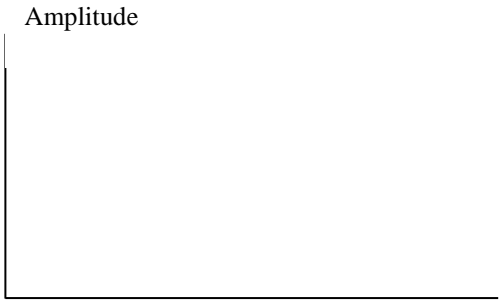

c)

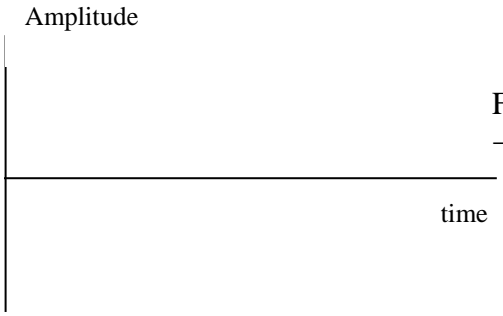

F.T. →

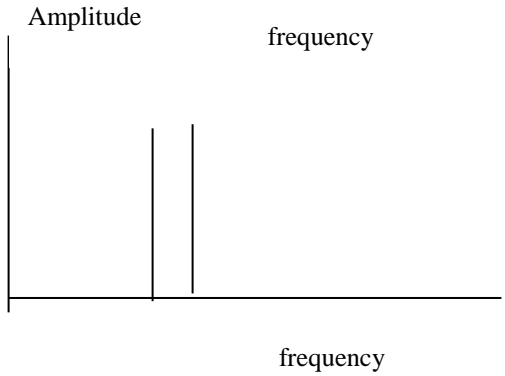